Education கல்வி අධ්‍යාපන

PROGRESS TOGETHER •

www.kalvi.lk

கல்வி வளங்கள் அனைத்தும் நமது இணையத்தளத்தில்...

தரம் 07

பரீட்சை வினாத்தாள்கள்

பாடப்புத்தகங்கள்

பயிற்சி கையேடுகள்

பாடக்குறிப்புகள்

கல்வி
Digital Learning Platform
kalvi.lk

தமிழ் மற்றும் ஆங்கிலமொழி மூலமான
இணையவழி வகுப்புகள்

075 287 1457

ONLINE CLASSES

FOR GRADE 06-11

JOIN NOW

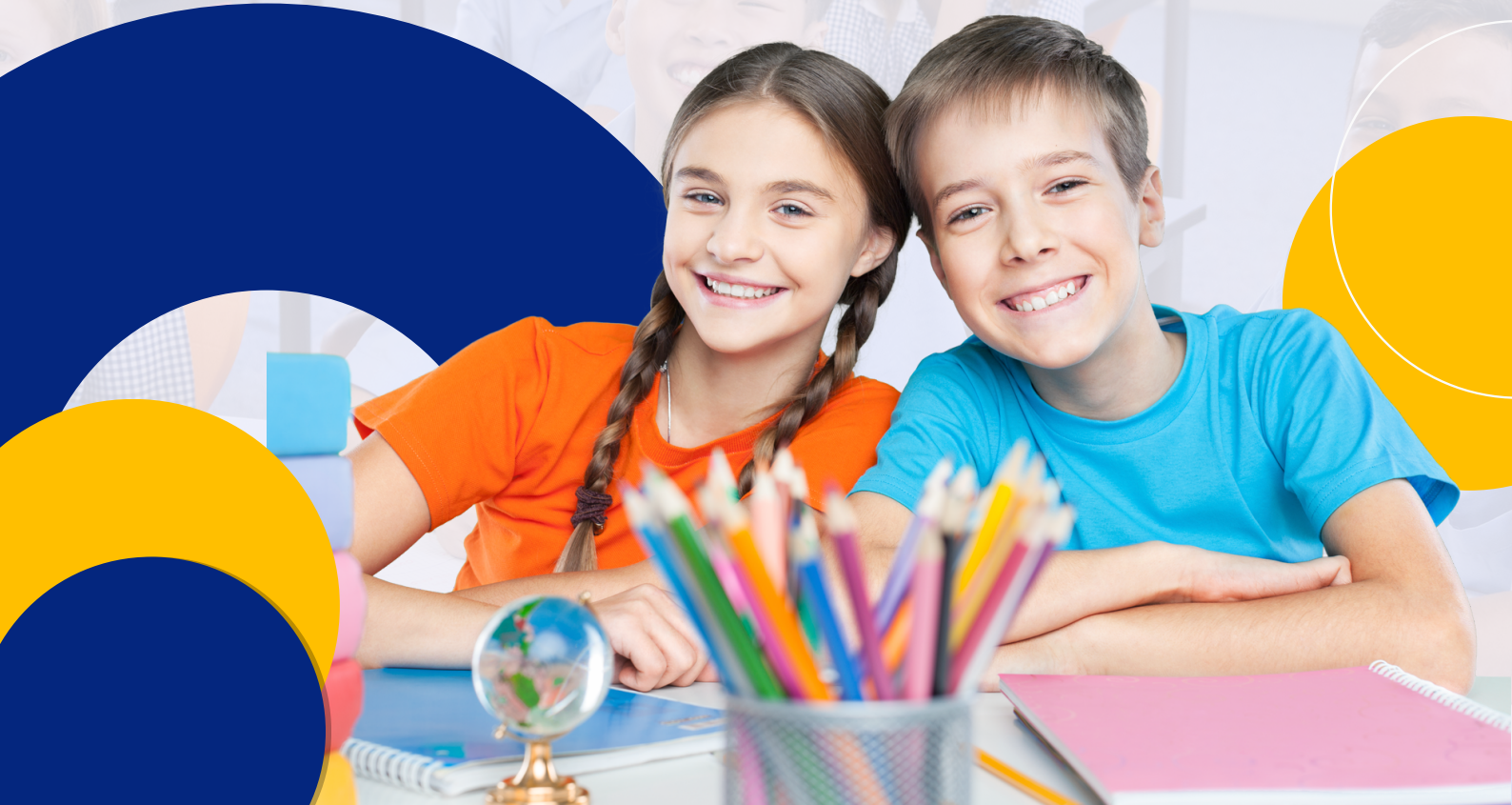

සියලු ම හිමිකම් ඇවිරිණි]

முழுப் பதிப்புரிமையுடையது]

All Rights Reserved]

බස්නාහිර පළාත් අධ්‍යාපන දෙපාර්තමේන්තුව - කොළඹ අධ්‍යාපන කලාපය

மேல் மாகாணக் கல்வித் திணைக்களம் - கொழும்பு கல்வி வலயம்

Western Provincial Education Department – Colombo Ed

දෙවන වාර ඇගයීම - 2017

இரண்டாம் தவணை மதிப்பீடு - 2017

6 ශ්‍රේණිය தரம் 6	භූගෝල විද්‍යාව I හා IIපත්‍රය புவியியல் வினாத்தாள்-1-11	පැය දෙකයි இரண்டு மணித்தியாலங்கள்

NAME /INDEX NUMBER : …….. CLASS : ……..

- **Questions 01-05, select the correct answer and underline.**

(01) The smallest administrative division
1. District
2. Divisional secretarial Division
3. Grama Niladhari Division
4. Province

(02) The instrument that is used to find the correct direction
1. Wind direction indicator
2. Barometer
3. Anemometer
4. Compass

(03) The main element of weather is,
1. Temperature
2. Rainfall
3. Wind
4. Air pressure

(04) The instrument used for measuring the speed of the wind
1. Wind direction indicator
2. Anemometer
3. Rain gauge
4. Thermometer

(05) The total number of provinces in Sri Lanka,
1. 24
2. 9
3. 25
4. 14000

- **Questions 06-10, read the statements given and write '✓' if it is correct and write '×' if it is incorrect within the given brackets.**

(06) Western Province consists of three districts. ( )

(07) Water in oceans, on land and in plants turn into vapour due to the heat

kalvi.lk

of the Sun. ( )

(08) Earth worms and termites are harmful to the environment. ( )

(09) Water vapour that rises up in the atmosphere cools and condenses. ( )

(10) The Department of Meteorology is located in the Gampaha District. ( )

- **Questions 11-15, select the appropriate answer from box given below.**

storm, breeze, Ambalangoda, Moratuwa, earthslips, millimetres, centimetres, temperature, rainfall

(11) ……. is famous for the traditional mask making industry.

(12) The sun provides …….. and temperature to the Earth.

(13) The wind that blows at a higher speed is called a ……

(14) Cultivation on mountain slopes causes ……..

(15) The rainfall is measured with the unit, ……

- **Questions 16-20, provide short answers.**

(16) Water is a …… resource which is essential for the existence of living being that helps in various purposes.

(17) …….. causes diseases related to the respiratory system.

(18) Land, water and ……. are considered as basic components of the immediate natural surroundings.

(19) Physical and ..... condition of people contribute towards the agricultural and industrial activities.

(20) The kitchen waste, plants and small pieces of hay, liquid cow dung can be used to prepare a …….. unit to fulfil the energy needs of your house.

kalvi.lk

Part II

- Question **number 1** is compulsory.
- Answer other **four** questions.
- Total number of questions to be answered is **five.**

(01)

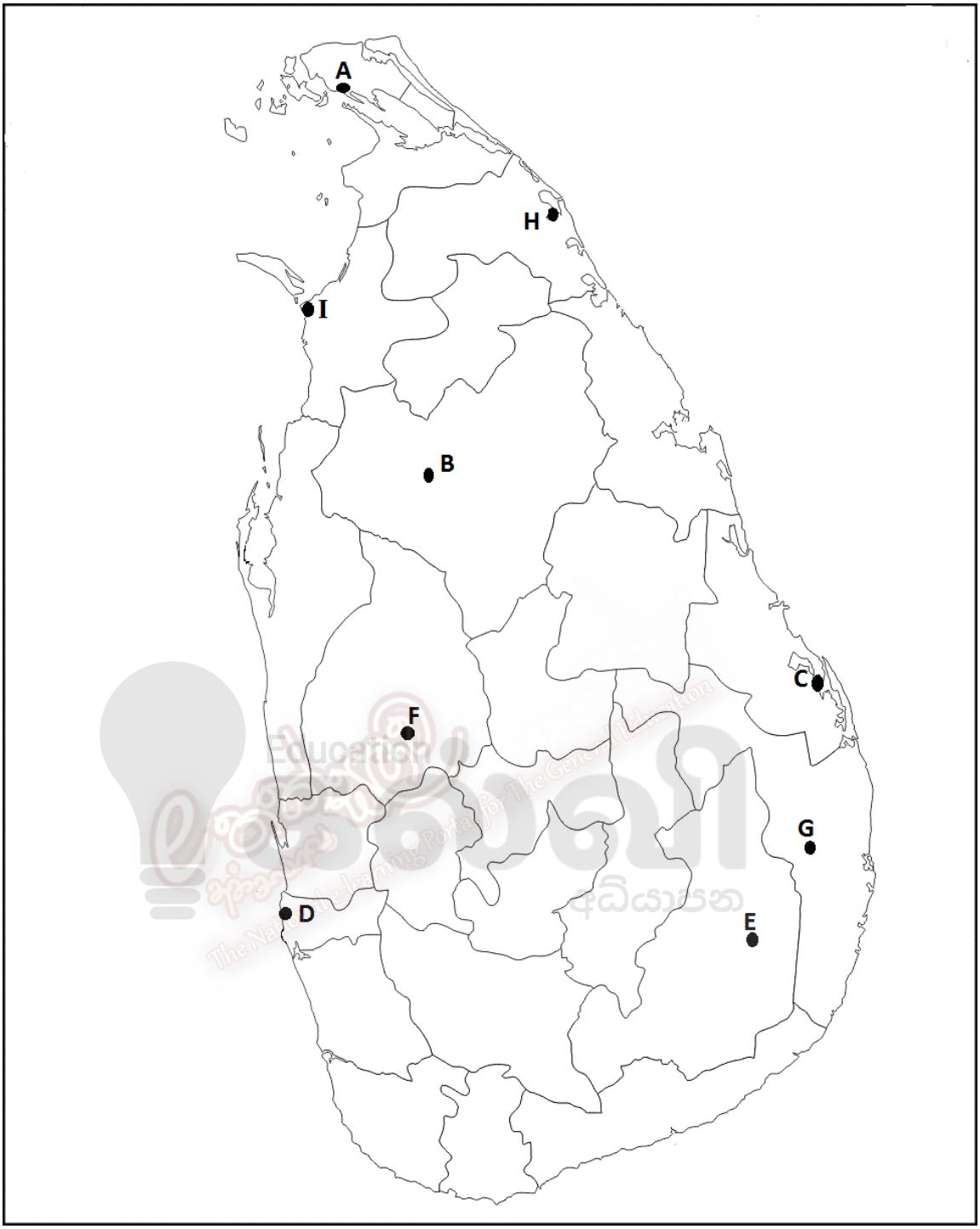

(i) Study the map given below and write the correct letter for each place.

Education
The National e-learning Portal for The General Education
අධ්‍යාපන

kalvi.lk

1. Mullativu
2. Kurunegala
3. Colombo
4. Anuradhapura
5. Jaffna
6. Moneragala
7. Ampara
8. Batticoloa
9. Mannar
10. Matara

(ii) Write the largest province and the smallest province of Sri Lanka

(12 marks)

kalvi.lk

(02) (i) Present the following information about the location of your school.

(a) Grama Niladhari Division

(b) District

(c) Province (3 marks)

(ii) Name four districts of the Northern Province. (4 marks)

(iii) (a) Draw the symbols to show the province and district boundaries using correct colours.

(b) Write three uses of plants to us (5 marks)

(03) (i) (a) Name the direction that is located between North and East.

(b) What are the two units used in measuring temperature? (3 marks)

(ii) Identify the below A, B, C and D pictures and name them respectively.

(4 marks)

A	B	C	D
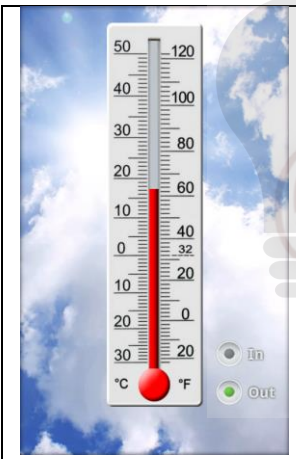	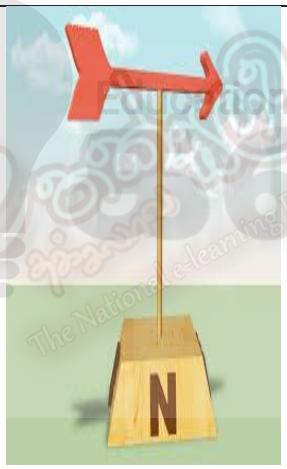	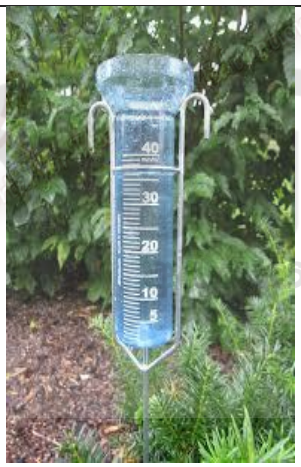	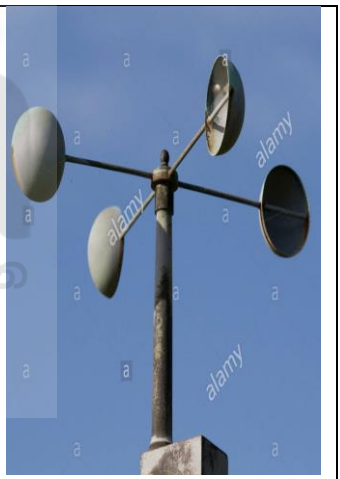

(iii) Name three elements of weather and name two people who need the information about the weather. (5 marks)

(04) (i) Mention three ethnic groups in Sri Lanka. (3 marks)

(ii)

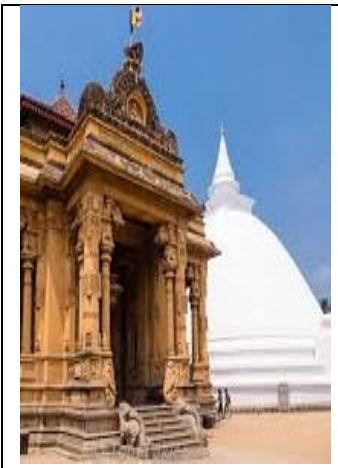

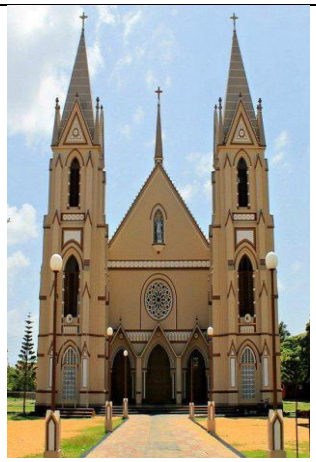

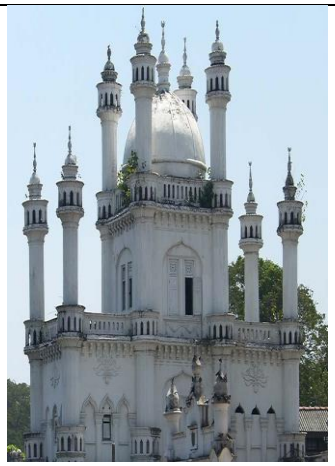

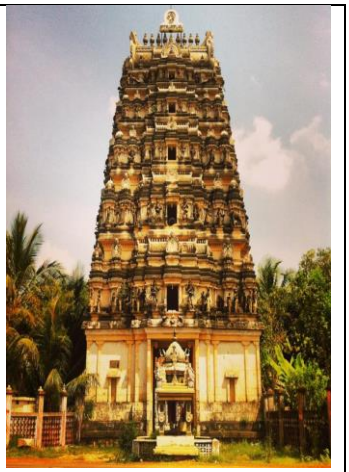

Name the religions of the given places of worship A, B, C and D. (4 marks)

A **B** **C** **D**

kalvi.lk

(iii) Write two crops that are cultivated in the dry zone and three crops in the wet zone. (5 marks)

(05) (i) Given below are the traditional industries of Sri Lanka. Name the places famous for each place.

(a) Brassware

(b) Mats

(c) Furniture (3 marks)

(ii) Among the economic activities found in the immediate surroundings of your school and home, the service sector is very important. Mention four services that are available in any region. (4 marks)

(iii) Write five various ways of utilizing the land which is a basic component of the environment. (5 marks)

(06) (i) Write 3 ways in which water is polluted? (3 marks)

(ii) Mention four types of energy sources. (4 marks)

(iii)

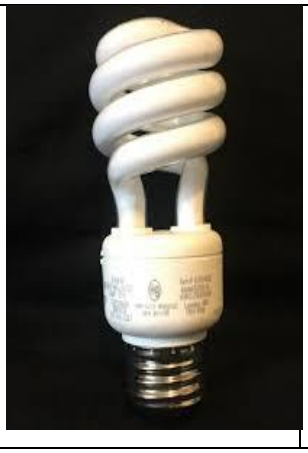

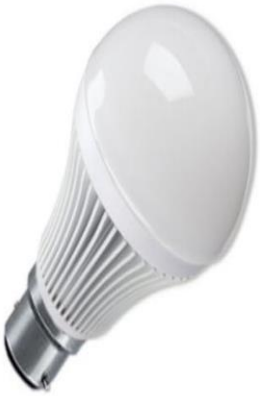

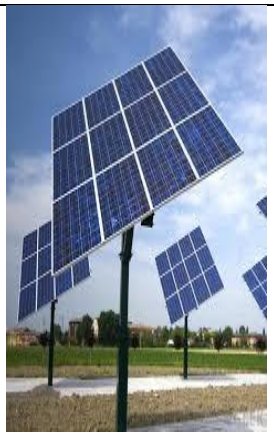

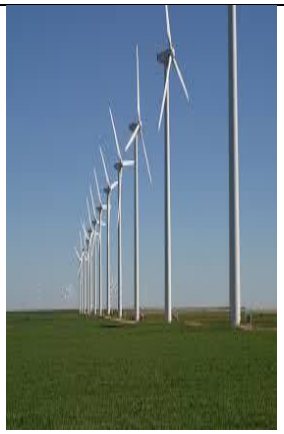

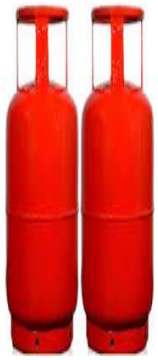

Name the following pictures A, B, C, D and E respectively. (5 marks)

A **B** **C** **D** **E**

kalvi.lk

(07) (i) Write three reasons for the increasing demand for energy. (3 marks)

(ii) Mention uses of the following animals to the environment or cultivation

A – Crow Pheasant

B – Termite

C – Earth worm

D – Bat (4 marks)

(iii) (a) Name three materials that are used in bio-gas unit.

(b) State two proper ways of disposing waste material. (5 marks)

Education
The National e-learning Portal for General Education
අධ්‍යාපන

kalvi.lk

Only for the Muslim schools

(08) (i) Write three basic components/ features of a map. (3 marks)

(ii) Name four main cardinal directions. (4 marks)

(iii) (a) Name two other districts bordering the district in which your school is located.

(b) Write three uses of the plants to us. (5 marks)

(09) (i) Southern province constitutes with three districts. Name them. (3 marks)

(ii) (a) Write two uses of the wind.

(b) Write two uses of rainfall. (4 marks)

(iii) (a) Some birds migrating to our country during the winter season as they are unable to bear the coldness there Write three such birds.

(b) State two industries which are based on the traditional knowledge?

(5 marks)

Education
The National e-learning Portal for The General Education
අධ්‍යාපන

kalvi.lk